Using Laboratory Measuring Devices

Measurement of Distance

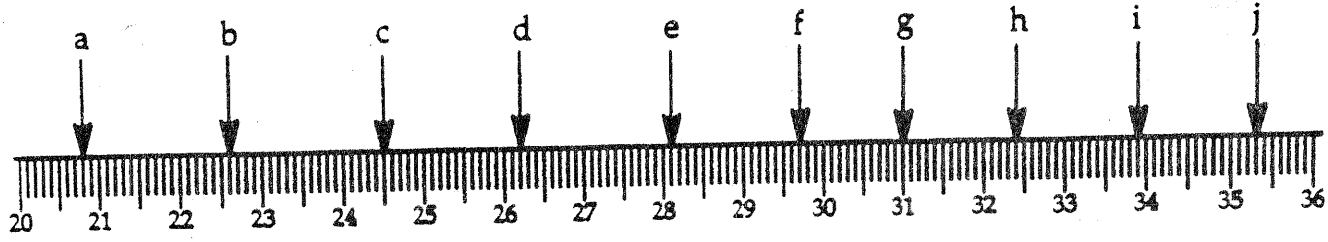

Find the distance marked to the nearest tenth of a centimeter for each of the following letters.

a _____cm b _____cm c _____cm d _____cm e _____cm

f _____cm g _____cm h _____cm i _____cm j _____cm

Measurement of Volume

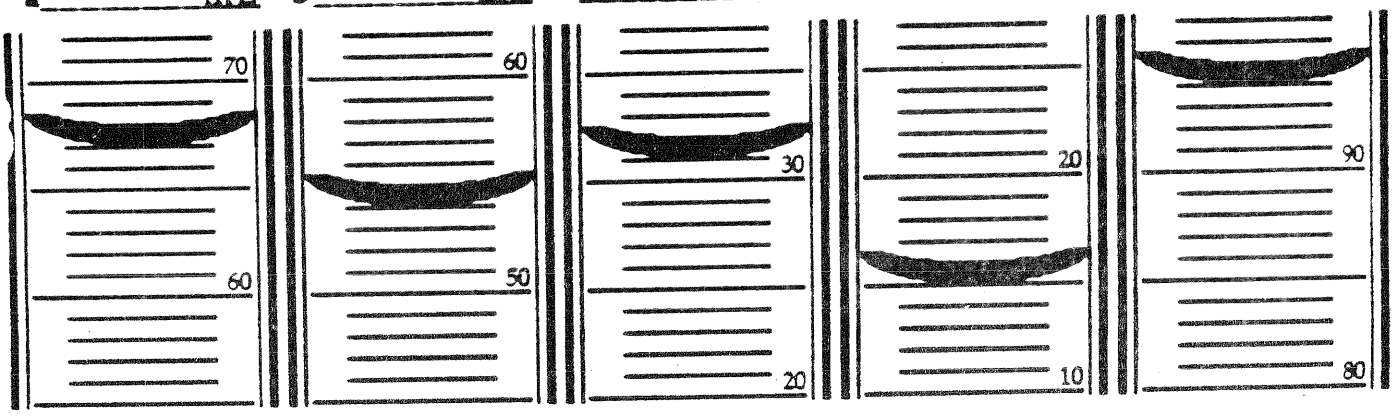

Find the volume of the liquid in each of the following graduated cylinders.

a _____mL b _____mL c _____mL d _____mL e _____mL

Metric Ruler: Determining Length

2.

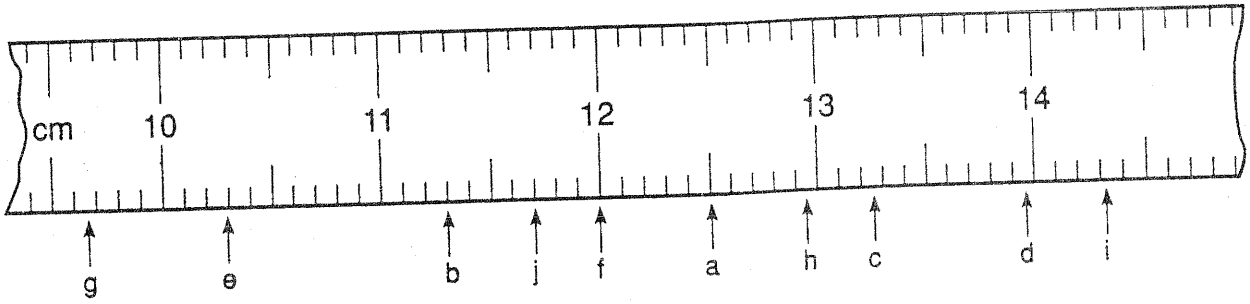

What lengths are indicated on this ruler?

a. _____ f. _____

b. _____ g. _____

c. _____ h. _____

d. _____ i. _____

e. _____ j. _____

Copyright Glencoe Division of Macmillan/McGraw-Hill
Users of *Merrill Physical Science* have the publisher's permission to reproduce this page.

NAME _____ DATE _____ CLASS _____

Graduated Cylinder: Measuring Liquid Volume

3.

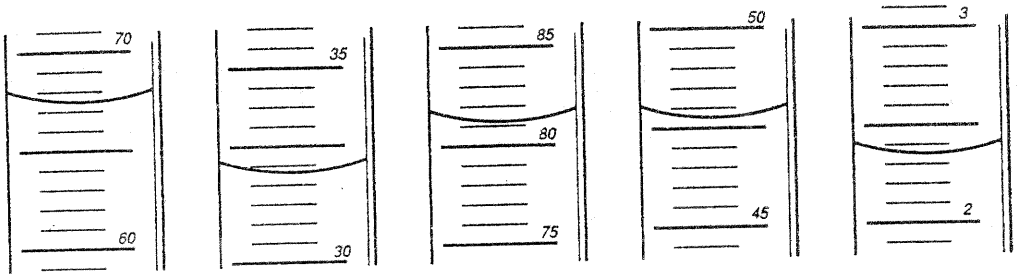

What volume is indicated on each of these graduated cylinders?

a. _____ b. _____ c. _____ d. _____ e. _____

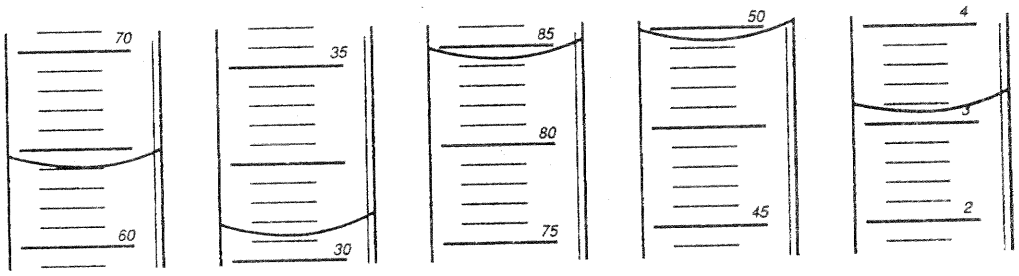

f. _____ g. _____ h. _____ i. _____ j. _____

Thermometer: Measuring Temperature

4.

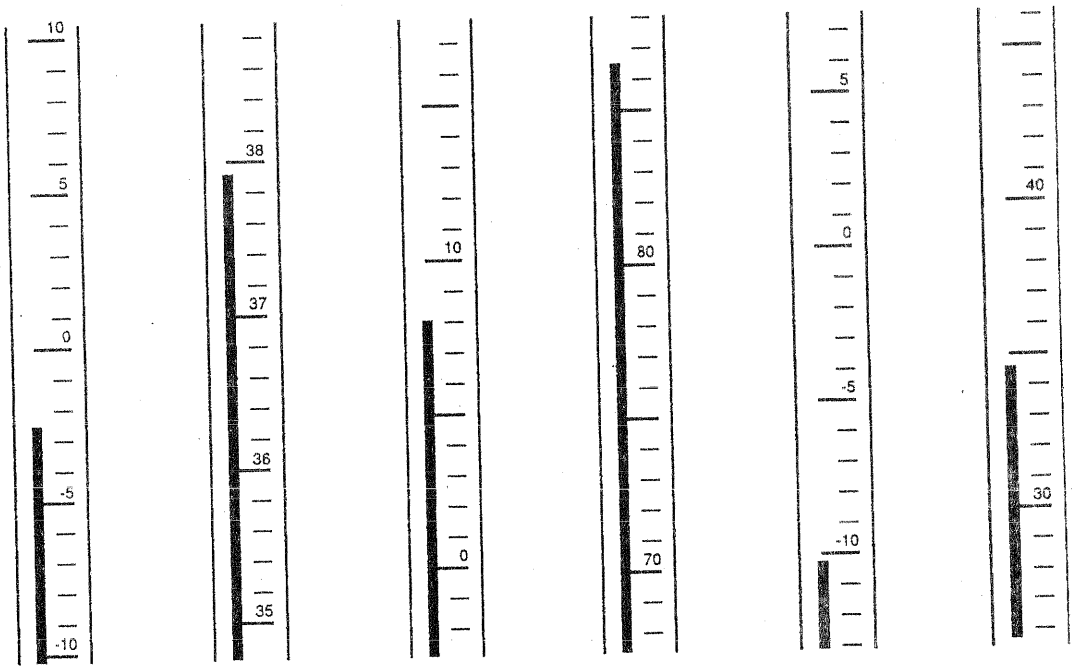

What temperature is indicated on each of these thermometers?

a. _____ b. _____ c. _____ d. _____ e. _____ f. _____

Copyright Glencoe Division of Macmillan/McGraw-Hill
Users of Merrill Physical Science have the publisher's permission to reproduce this page.